M12/3/GEOGR/SP2/ENG/TZ0/XX/Q

22125203

International Baccalaureate®
Baccalauréat International
Bachillerato Internacional

GEOGRAPHY
STANDARD LEVEL
PAPER 2

Monday 7 May 2012 (morning)

1 hour 20 minutes

INSTRUCTIONS TO CANDIDATES

- Do not open this examination paper until instructed to do so.
- Answer two questions. Each question is worth *[20 marks]*.
- Each question must be selected from a different optional theme, A – G.
- Do not answer two questions on the same optional theme.
- Use case studies, examples, maps and/or diagrams where relevant.
- A copy of the Geography Paper 2 Resources Booklet is required for this paper.
- The maximum mark for this examination paper is *[40 marks]*.

2212-5203

© International Baccalaureate Organization 2012

https://xtremepape.rs/

*Answer **two** questions. Each question must be selected from a different optional theme. (Do not answer two questions on the same optional theme.)*

Wherever possible, answers should include case studies and examples, and where relevant, large, well drawn maps and diagrams.

Optional Theme A — Freshwater – issues and conflicts

1.

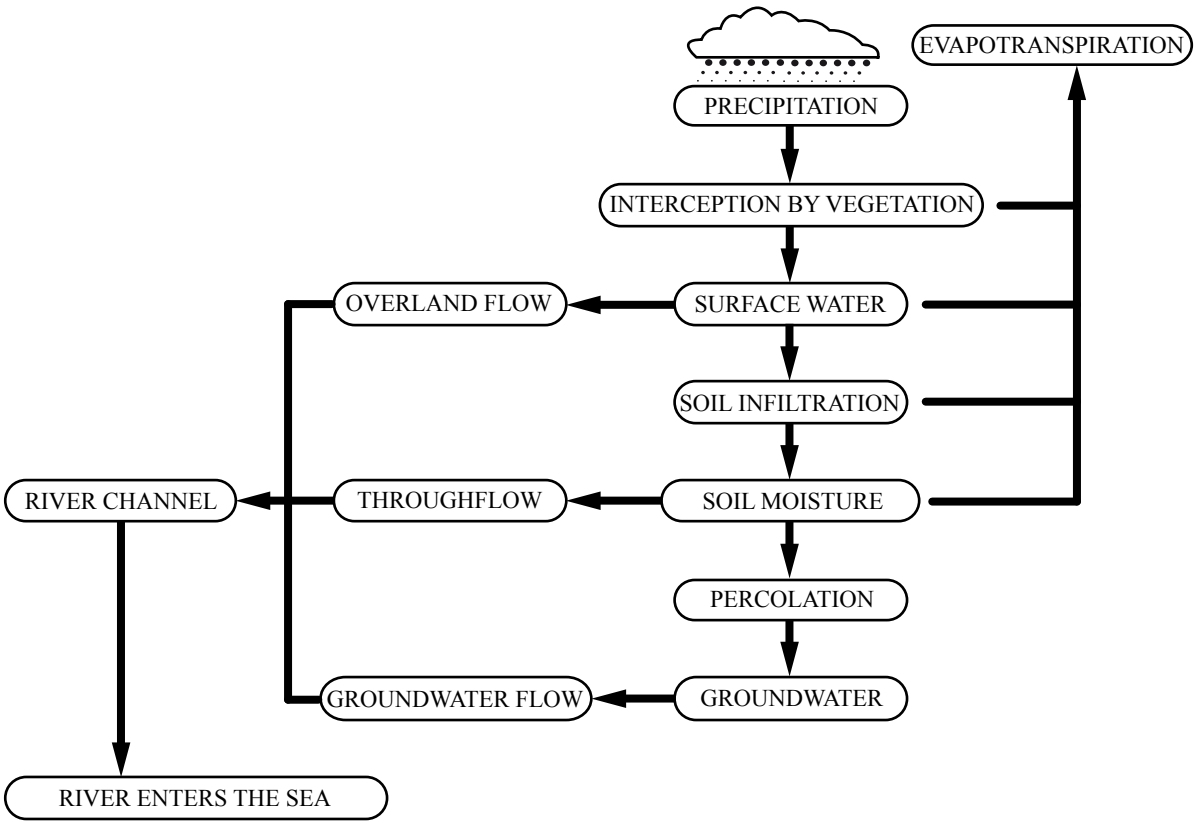

The diagram shows the inputs, outputs, stores and transfers that occur within a drainage basin as an open system.

[Source: adapted from http://www.bbc.co.uk/scotland/education/int/geog/rivers/images/basin/diag_processes.gif]

(a) Identify **two transfers** and **two stores** shown in the diagram. *[2+2]*

(b) Explain **three** ways in which human activity can reduce the time taken for water to pass through the system. *[2+2+2]*

(c) Examine how an international conflict has arisen as a result of competing demands for freshwater. *[10]*

https://xtremepape.rs/

2. *If you choose to answer this question refer to the map on pages 2 and 3 in the Resources Booklet.*

The map extract shows an area in western Mexico. The scale of the map is 1:250000 and the contour interval is 100 metres.

(a) Describe the geographical characteristics of the Río Grande de Santiago downstream from La Presa. *[4]*

(b) Analyse how the freshwater resources shown in box A on the map could be used for different purposes. *[6]*

(c) "People should not try to prevent rivers from flooding." Discuss this statement. *[10]*

https://xtremepape.rs/

Optional Theme B — Oceans and their coastal margins

3. *If you choose to answer this question refer to the map on page 4 in the Resources Booklet.*

The map shows surface ocean currents in the Atlantic Ocean in January.

(a) Describe the pattern of ocean currents shown on the map. *[4]*

(b) Explain the functioning and importance of the oceanic conveyor belt. *[6]*

(c) "Ocean fishing can never be sustainable." Discuss this statement. *[10]*

4. (a) Identify **two** abiotic resources found in each of the following:

(i) continental shelf areas, *[2]*

(ii) ocean floor deposits. *[2]*

(b) Explain **three** consequences of oil pollution in oceans. *[2+2+2]*

(c) Examine the effects of the loss of coral reefs and mangrove swamps. *[10]*

https://xtremepape.rs/

Optional Theme C — Extreme environments

5. *If you choose to answer this question refer to the photograph on page 5 in the Resources Booklet.*

The photograph shows a periglacial landscape in southern Iceland.

(a) Briefly describe **two** erosional landforms shown in this photograph. *[2+2]*

(b) Explain **three** ways in which the characteristics of periglacial environments hinder resource development. *[2+2+2]*

(c) With reference to **one or more** extreme environments, discuss whether human activities can be sustainable. *[10]*

6. (a) Describe the climatic characteristics of **either** periglacial **or** glacial environments. *[4]*

(b) Explain **two** landforms associated with deposition by glaciers. *[3+3]*

(c) Examine the opportunities and challenges for agriculture in hot, arid areas. *[10]*

https://xtremepape.rs/

Optional Theme D — Hazards and disasters – risk assessment and response

7. *If you choose to answer this question refer to the map on page 6 in the Resources Booklet.*

The map shows the world distribution of severe drought events from 1974 to 2004.

(a) Describe the distribution of areas in the northern hemisphere that have been affected by **five or more** severe drought events from 1974 to 2004. *[4]*

(b) Analyse **three** ways in which communities can reduce the impact of drought. *[2+2+2]*

(c) "Hazard preparedness is more important than hazard prediction." Discuss this statement with reference to any **one** hazard other than drought. *[10]*

8. (a) Define:

(i) *hazard risk*, *[2]*

(ii) *hazard probability*. *[2]*

(b) Explain **three** factors that affect the way that people perceive hazards. *[2+2+2]*

(c) Examine the impact of a recent human-induced (technological) hazard event. *[10]*

https://xtremepape.rs/

Optional Theme E — Leisure, sport and tourism

9. *If you choose to answer this question refer to the map on page 7 in the Resources Booklet.*

The map shows an area in Utah, USA, where tourism is important.

(a) Identify **one** possible heritage tourism location **and one** possible ecotourism location shown on the map and justify your choice. *[2+2]*

(b) Explain how the carrying capacity may be different for **two** of the activities at Three Peaks recreation area. *[6]*

(c) Discuss the factors affecting the distribution of leisure facilities in urban areas. *[10]*

10. (a) Define:

(i) *leisure*, *[2]*

(ii) *tourism*. *[2]*

(b) Analyse **three** geographic factors, other than accessibility and affluence, that determine levels of participation in **one** named sport you have studied. *[2+2+2]*

(c) Compare the influence of accessibility and affluence on the growth of **either** recreation **or** tourism **or** sport. *[10]*

https://xtremepape.rs/

Optional Theme F — The geography of food and health

11. (a) (i) Define the term *health-adjusted life expectancy*. *[2]*

(ii) State **one** reason why this is a better measure of the health of a population than child mortality. *[2]*

(b) Referring to **one or more** diseases, explain how **three** geographic factors influence the spread of disease. *[2+2+2]*

(c) "Affluent societies are less affected by disease than those with a high level of poverty." Discuss this statement. *[10]*

12.

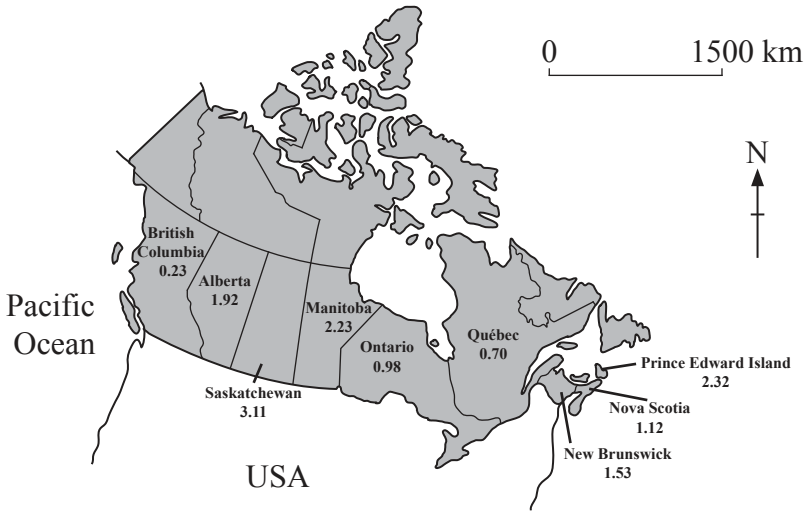

The map shows the energy efficiency ratios for agriculture in selected provinces in Canada.

[Source: adapted from T McRae, CAS Smith and LJ Gregorich (eds.), (2000), *Environmental Sustainability of Canadian Agriculture: Report of the Agri-Environmental Indicator Project. A Summary.* Ottawa: Agriculture and Agri-Food Canada]

(a) Identify the province with the most efficient energy ratio. *[1]*

(b) Describe the pattern of energy efficiency ratios shown on the map. *[3]*

(c) Suggest **three** reasons why energy efficiency ratios vary within a country or region. *[2+2+2]*

(d) Examine recent changes in agricultural systems that have led to increased food availability in some areas. *[10]*

https://xtremepape.rs/

Optional Theme G — Urban environments

13. *If you choose to answer this question refer to the satellite images on page 8 in the Resources Booklet.*

The false-colour satellite images compare the Pearl River Delta in southern China in 1979 and 2003.

(a) Describe the pattern of urban growth since 1979. *[4]*

(b) Suggest **three** reasons for the rapid growth of some cities. *[2+2+2]*

(c) Examine the factors that determine the socio-economic characteristics and location of residential areas within cities. *[10]*

14.

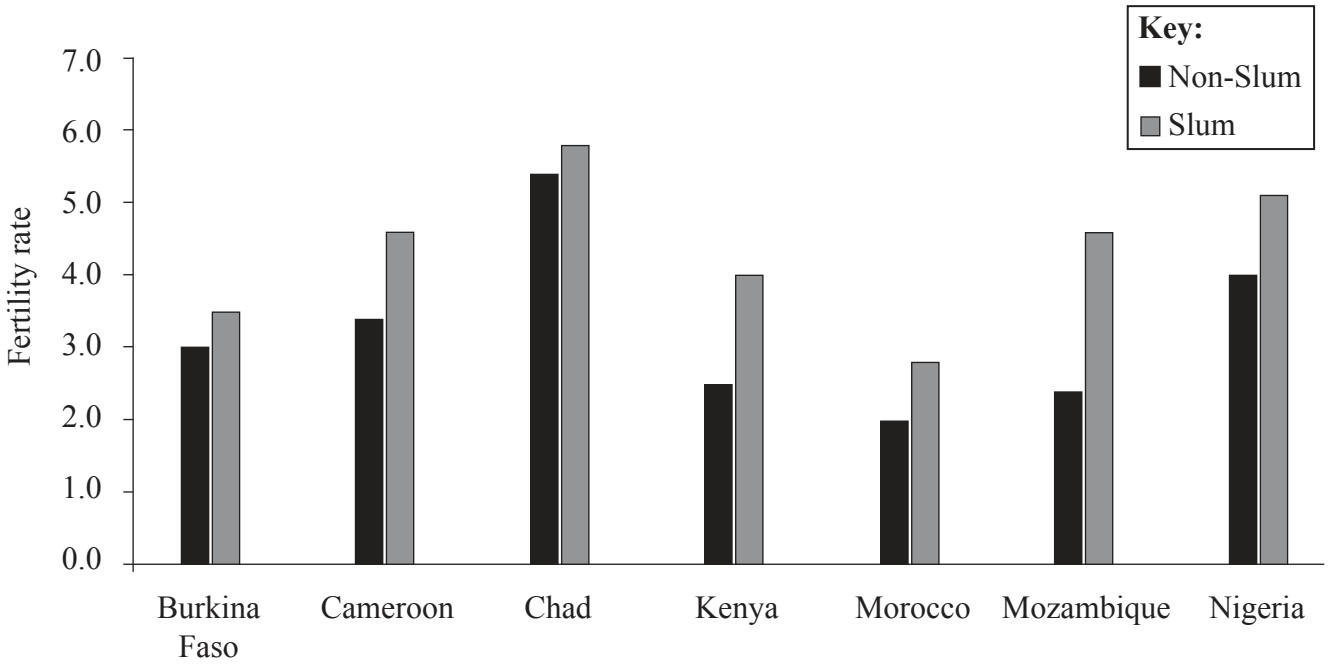

The graph shows fertility rates in 2006 for slum and non-slum areas in various African countries. Fertility is an indicator of poverty.

[Source: adapted from *State of World Population* (2007), UNFPA]

(a) Describe the differences in fertility shown on the graph. *[4]*

(b) Explain **three** other social differences between slum and non-slum populations. *[2+2+2]*

(c) Evaluate the effectiveness of **one or more** strategies to control rapid city growth resulting from in-migration. *[10]*

https://xtremepape.rs/